MAT 203 -- Homework #3

(1) Classify the following wallpaper patterns, providing in each case two (glide) reflections (one of each kind) and two diagonal translations:

(a)

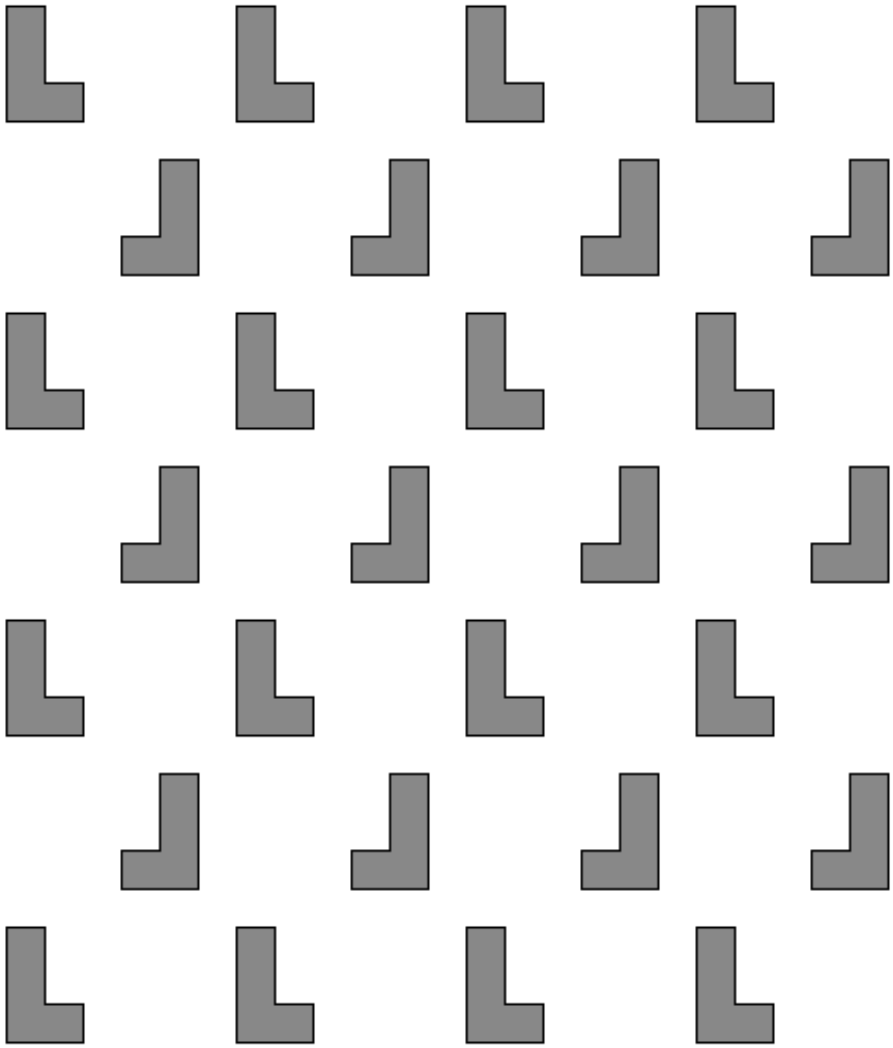

(b)

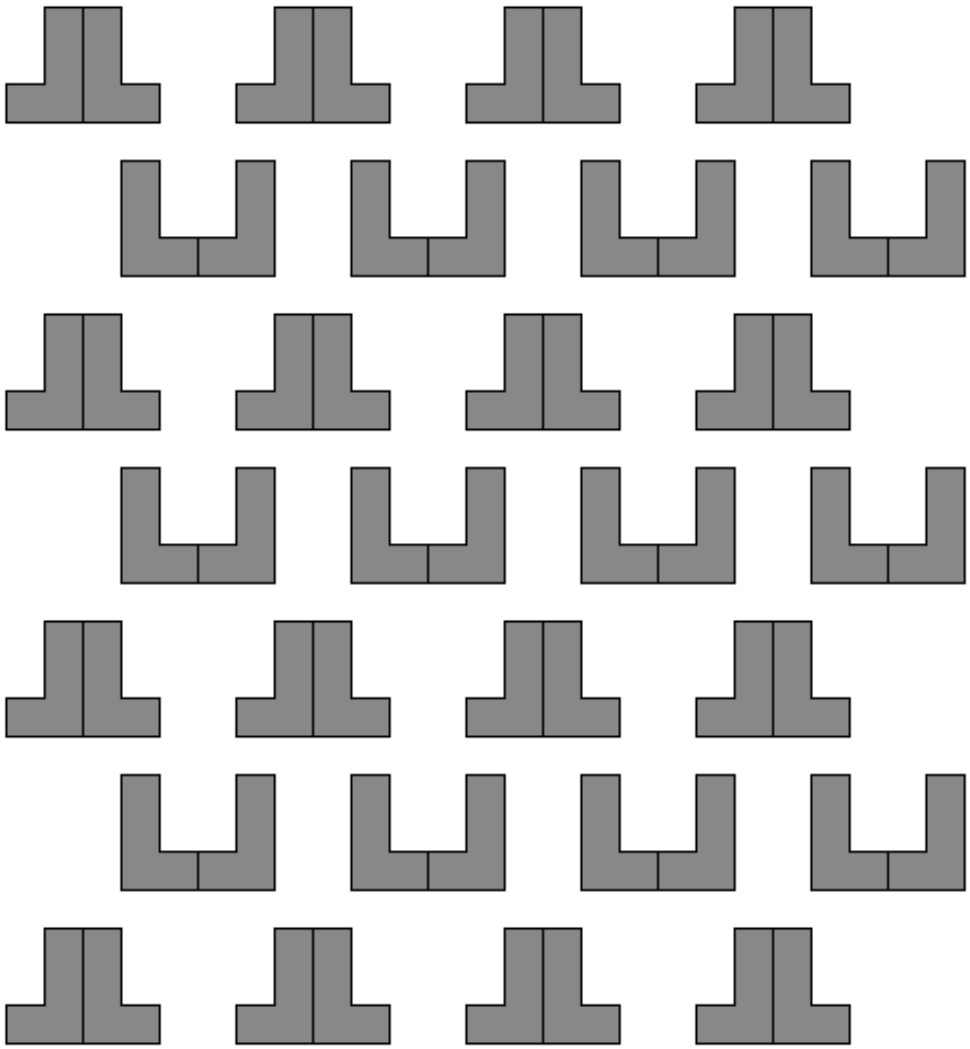

(c)

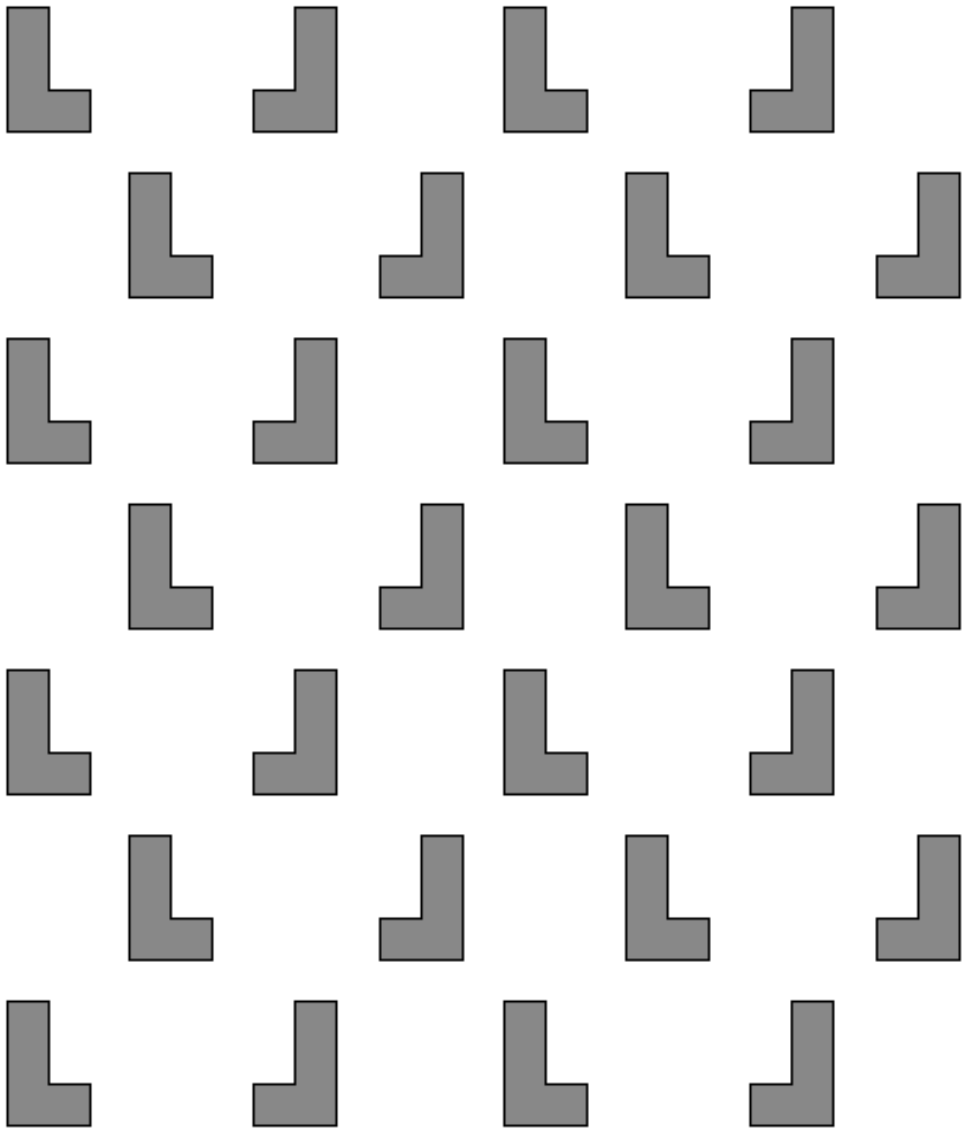

(d)

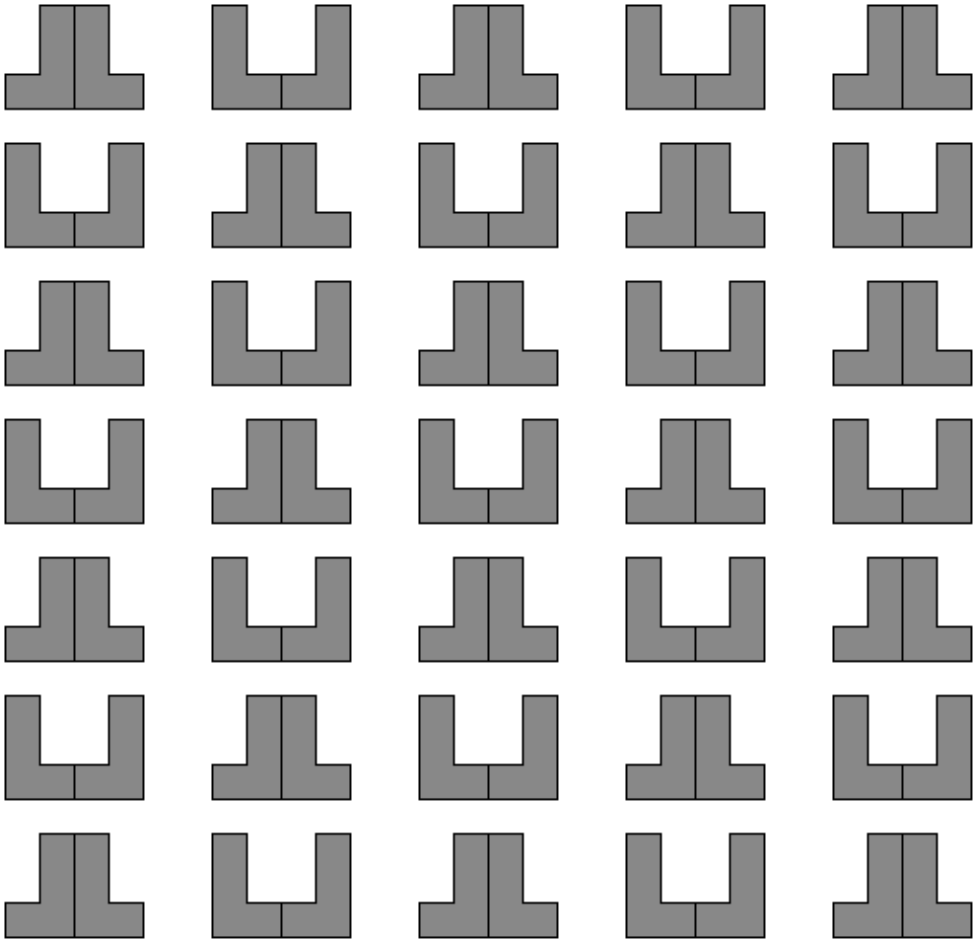

(2)

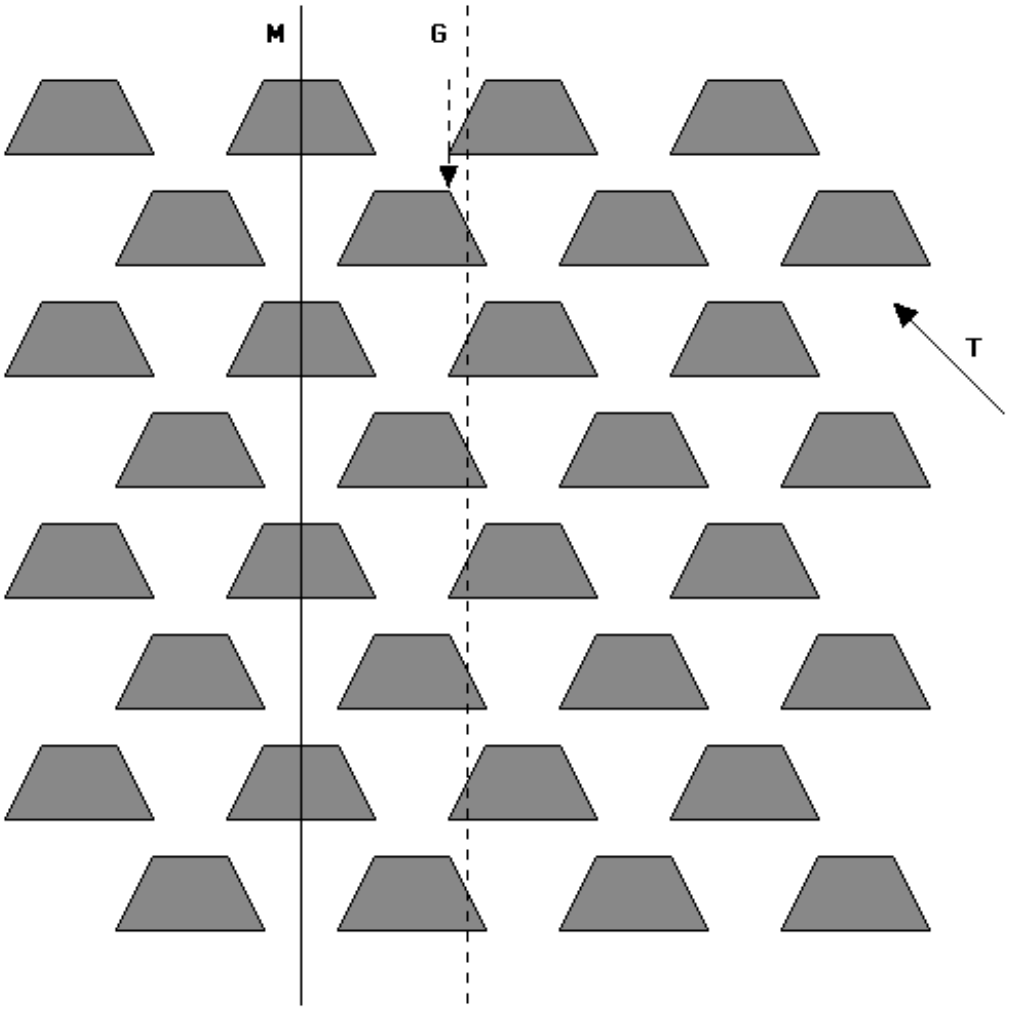

Determine the following isometry compositions: **M**∗**G**, **G**∗**M**, **M**∗**T**, **T**∗**M**, **G**∗**T**, **T**∗**G**.