MAT 203 -- Homework #11

Classify the following two-colored wallpaper patterns:

(a)

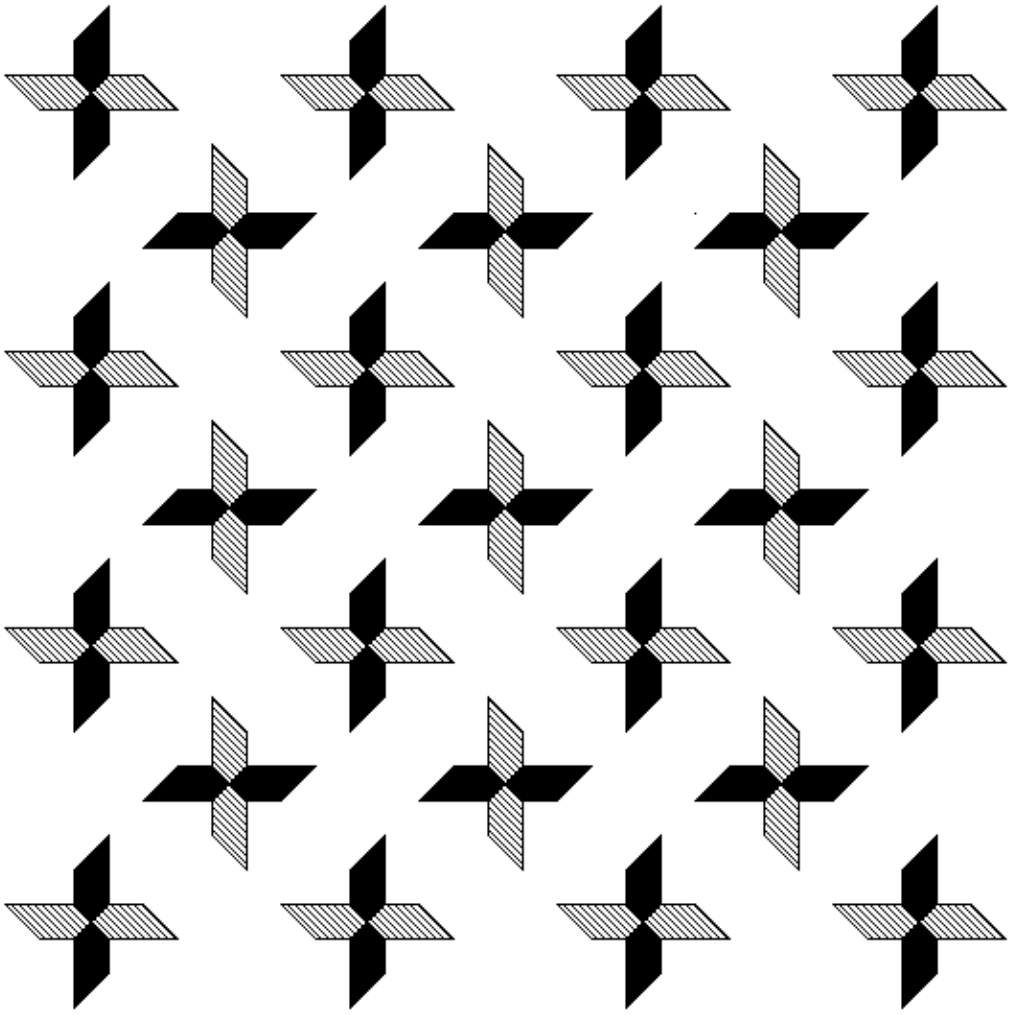

(b)

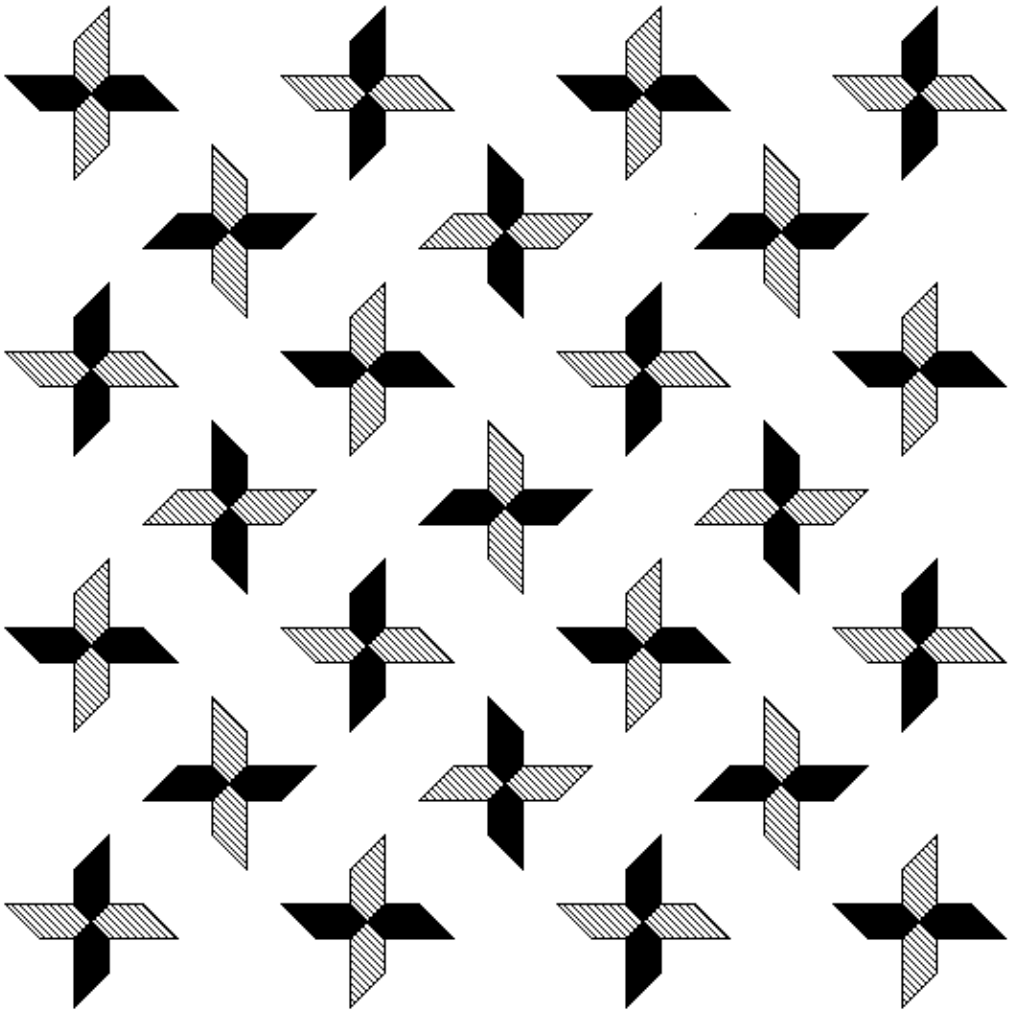

(c)

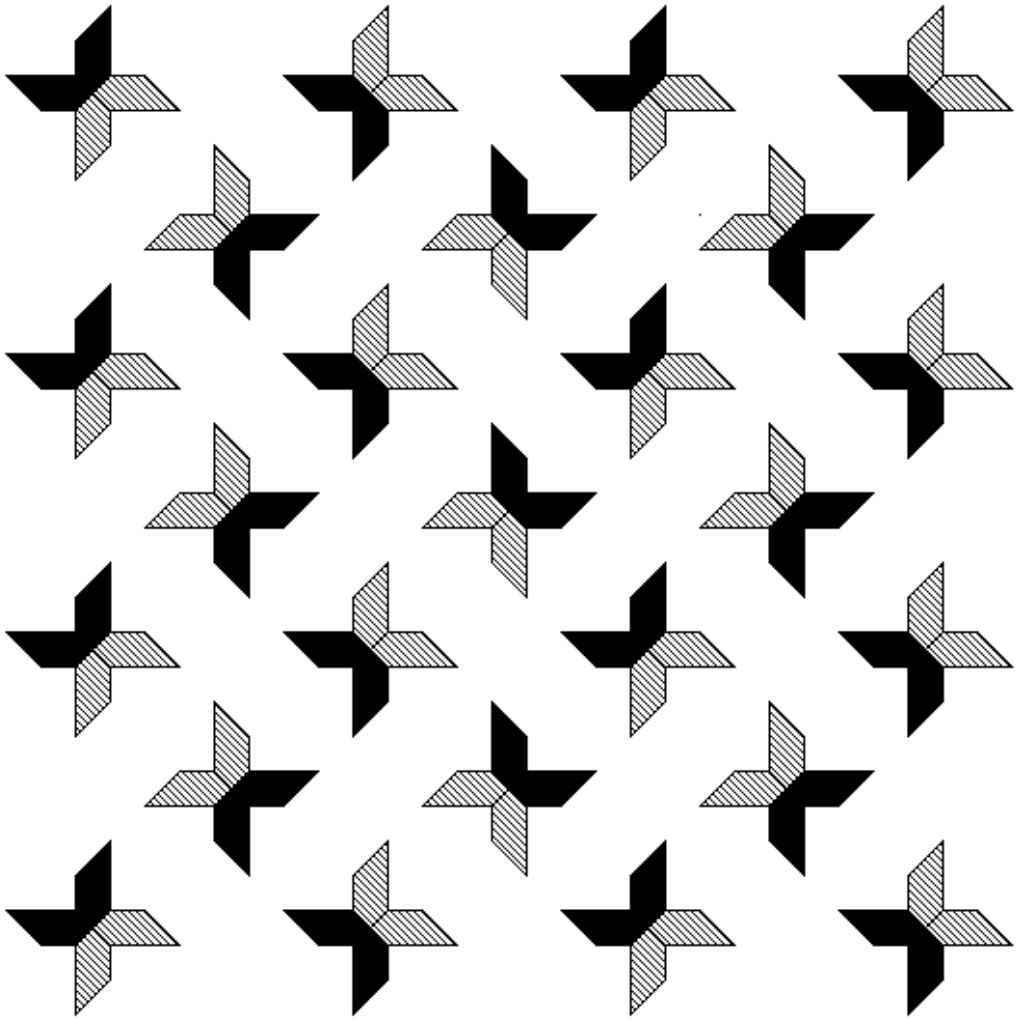

(d)

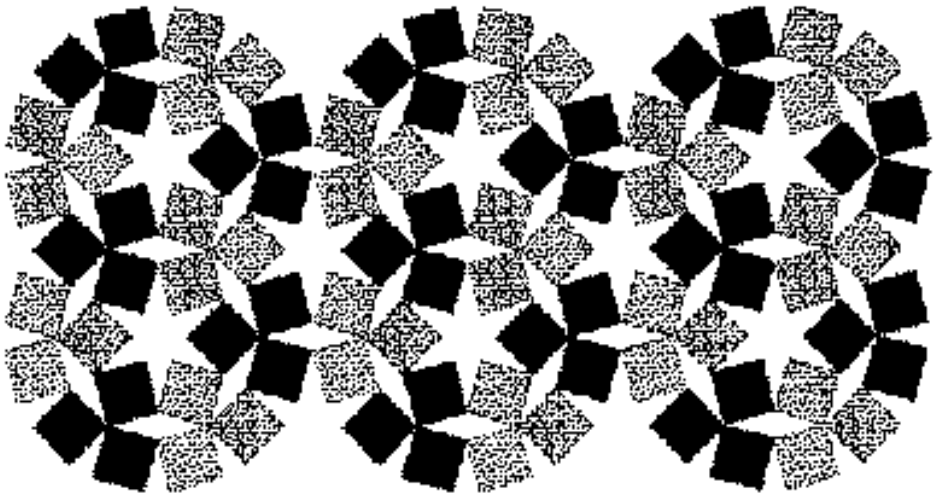

(e)

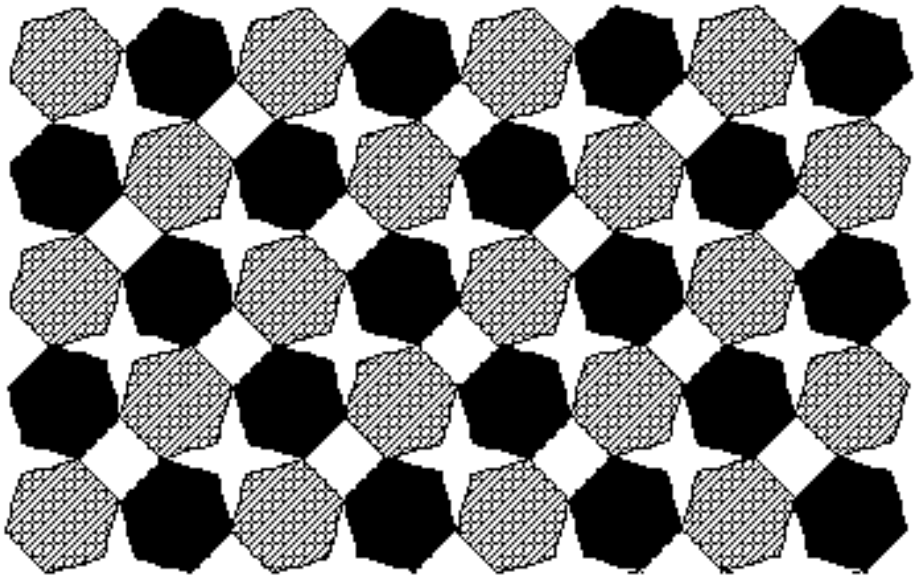