MAT 203 -- Homework #10

Color as indicated and classify the following **pmg**-generated patterns, showing color-inconsistent isometries as appropriate:

(1)

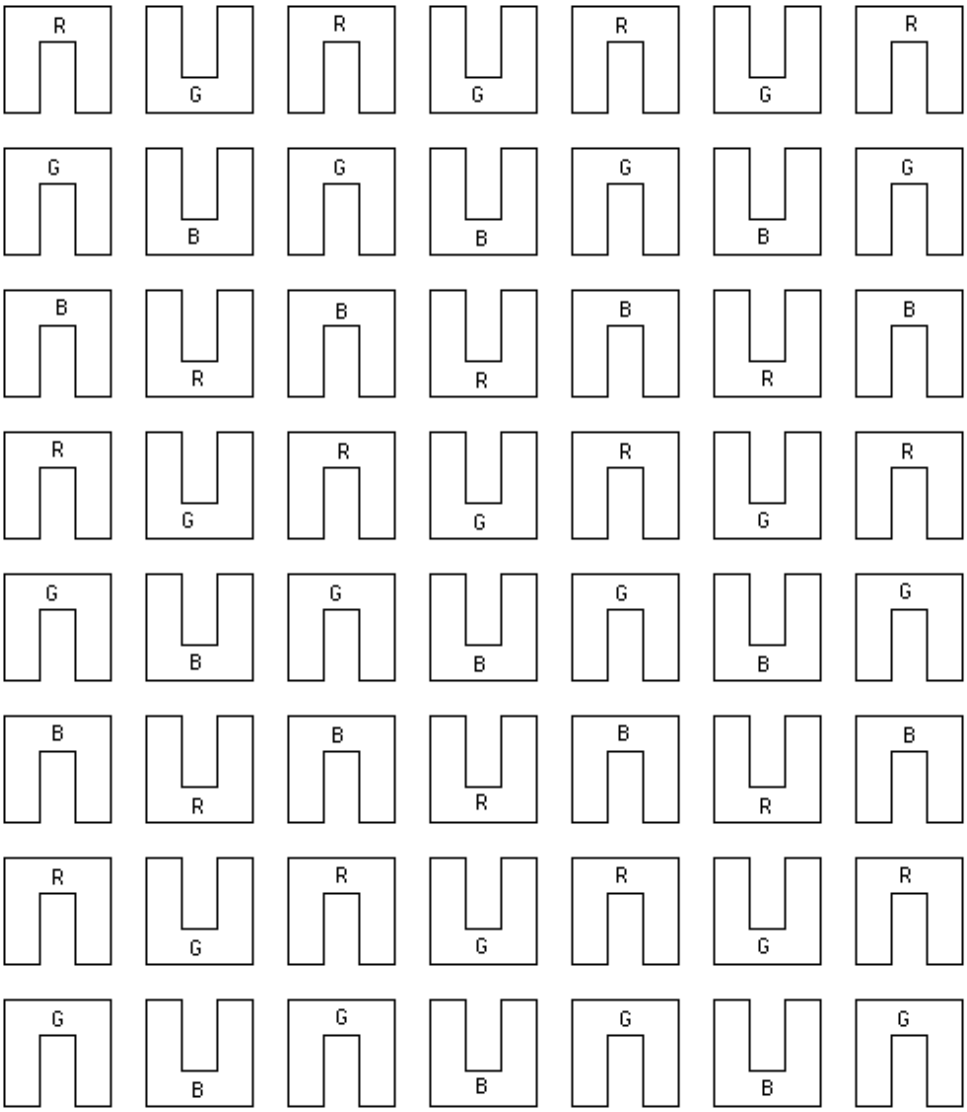

(2)

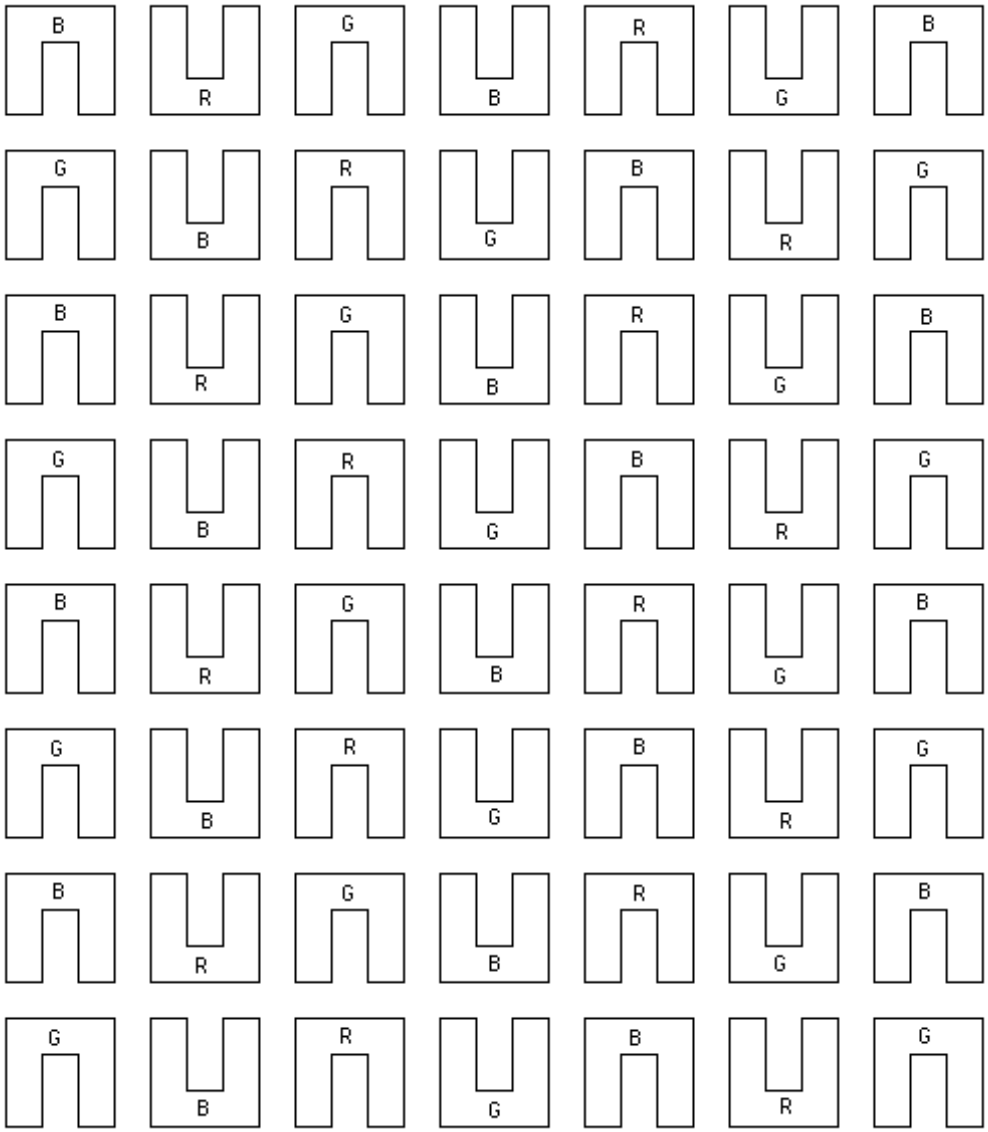
B G R B G B
G B R G B G R
B R G B R B G
G B R G B G R
B R G B R B G
G B R G B G R
B R G B R B G
G B R G B G R

(3)

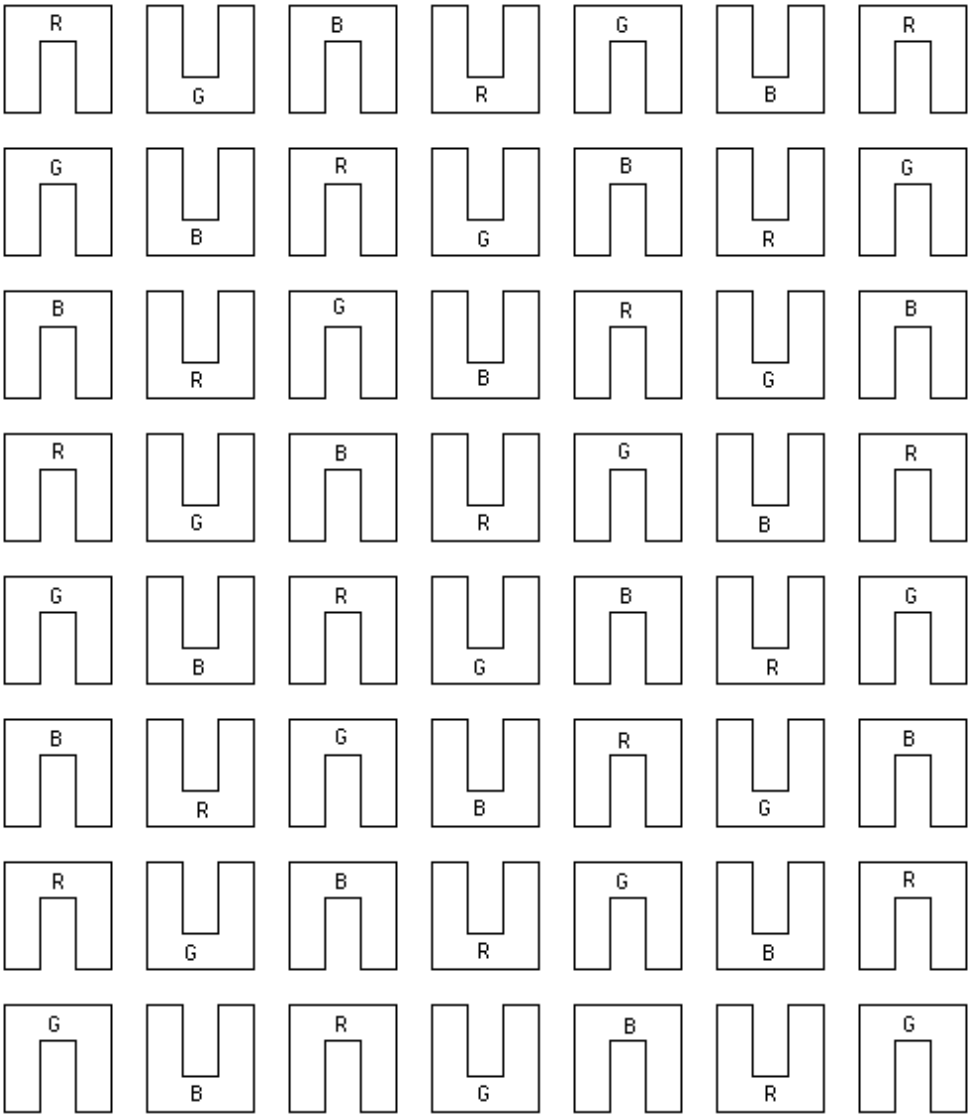

(4)

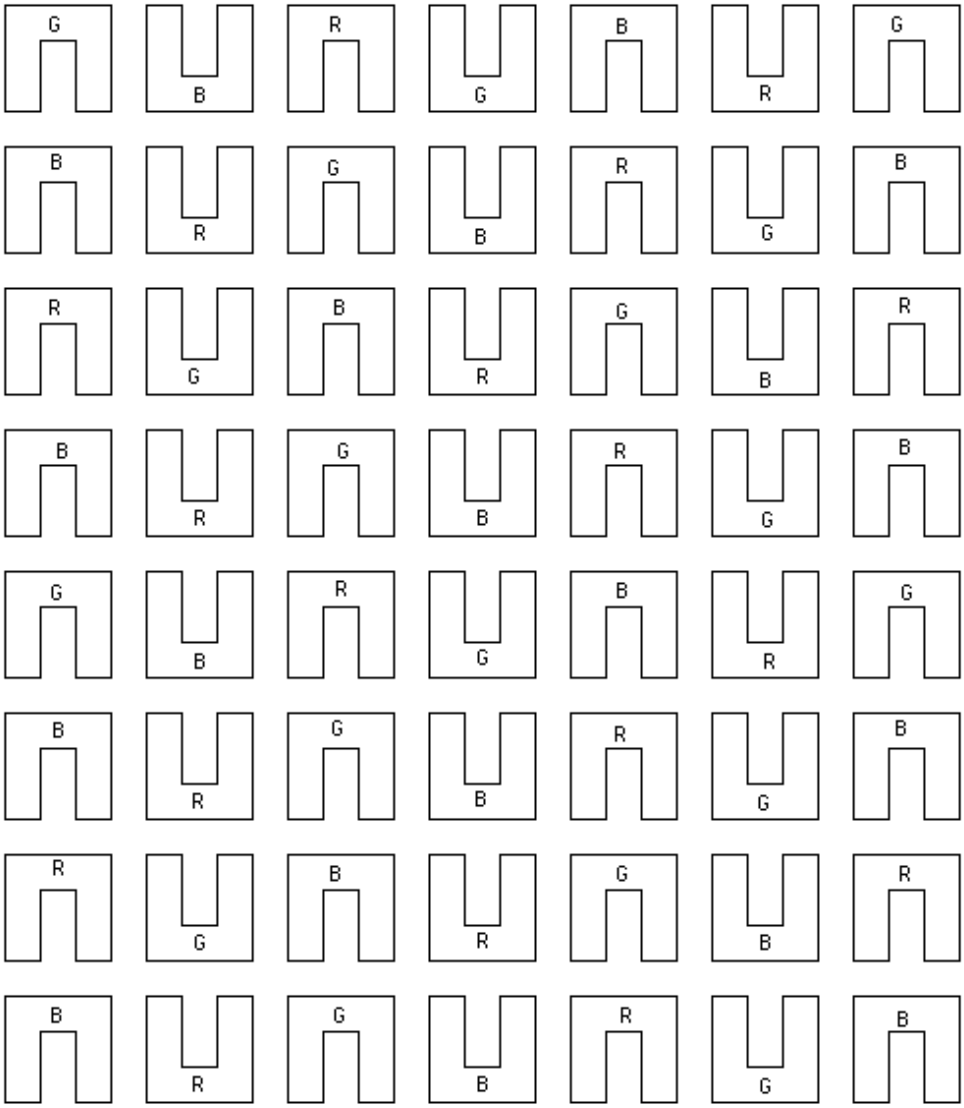