MAT 203 -- Homework #4

'Multiply' each of the given patterns by the given half turn and classify the resulting pattern:

(1)

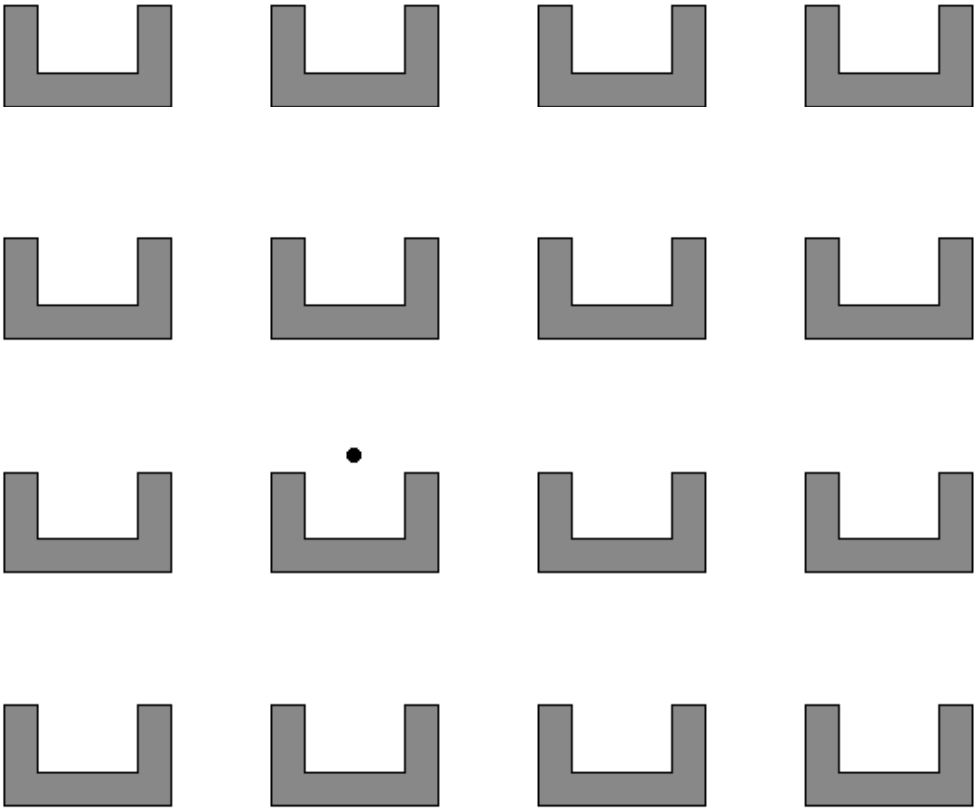

(2)

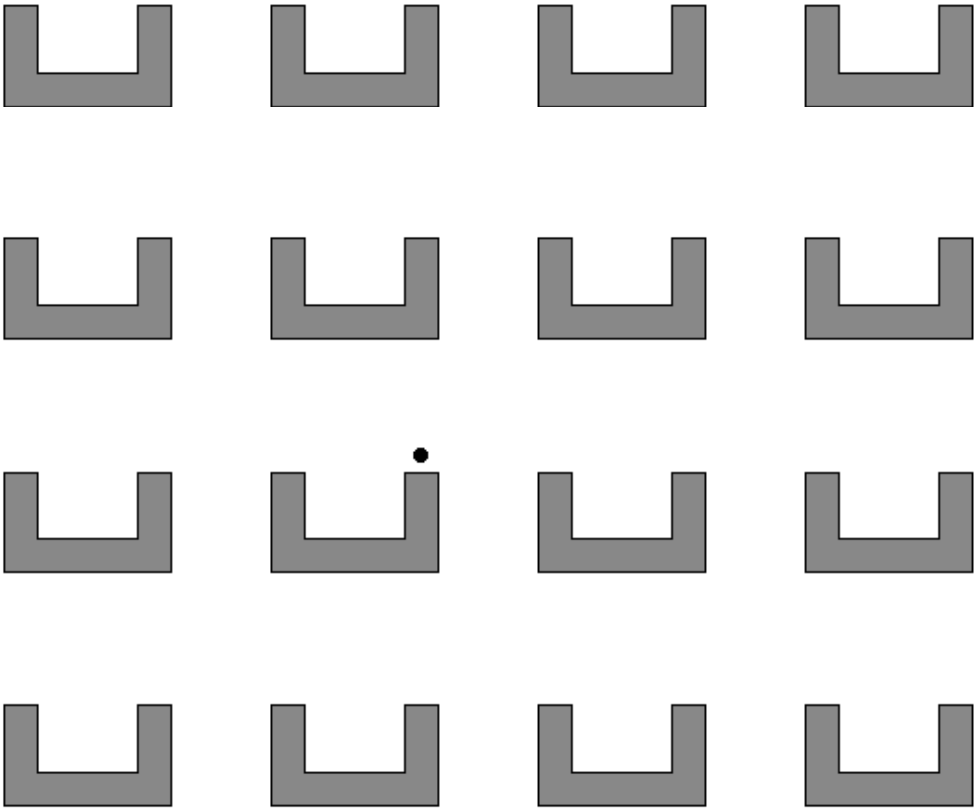

(3)

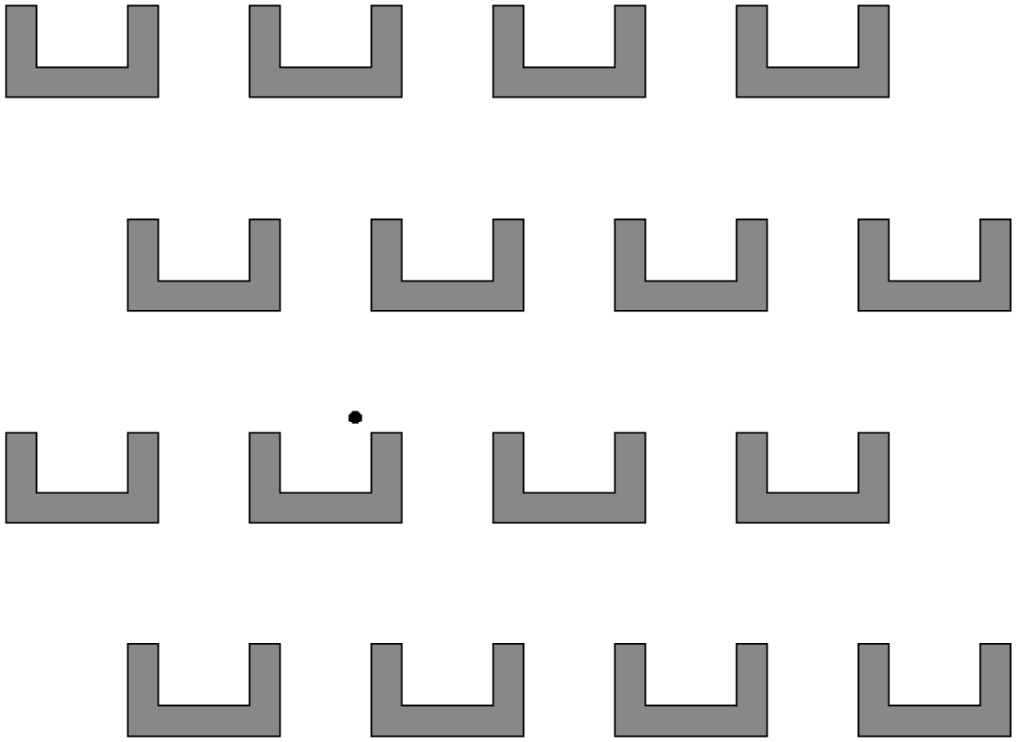

(4)

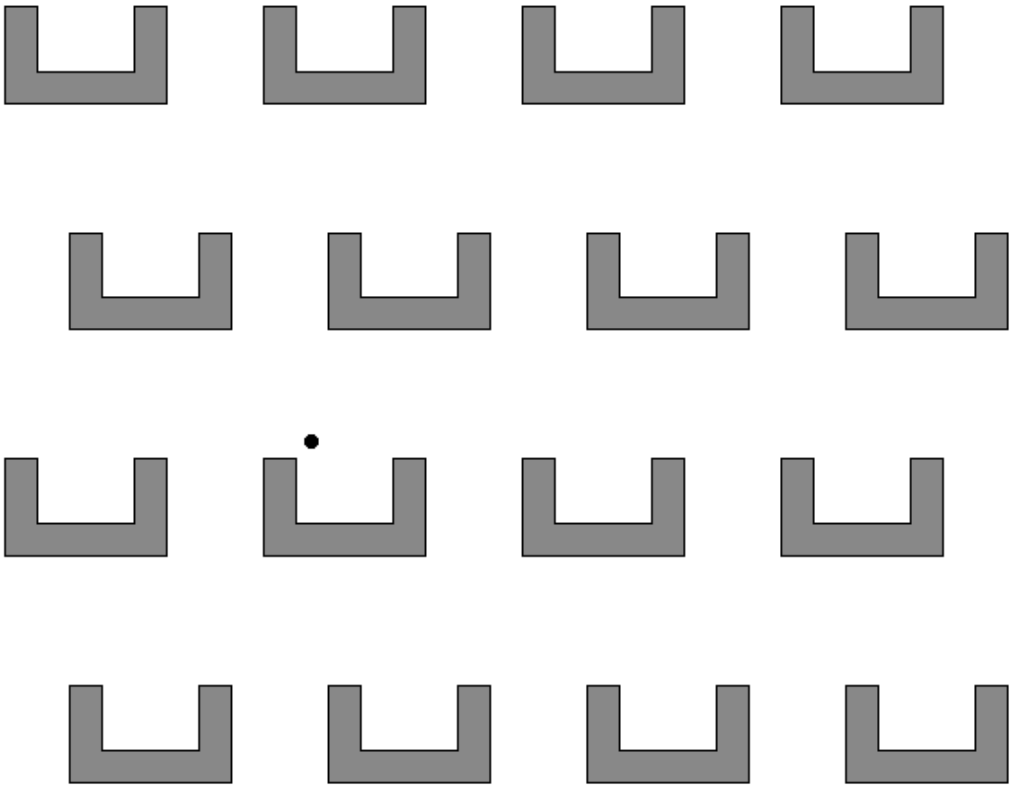

(5)

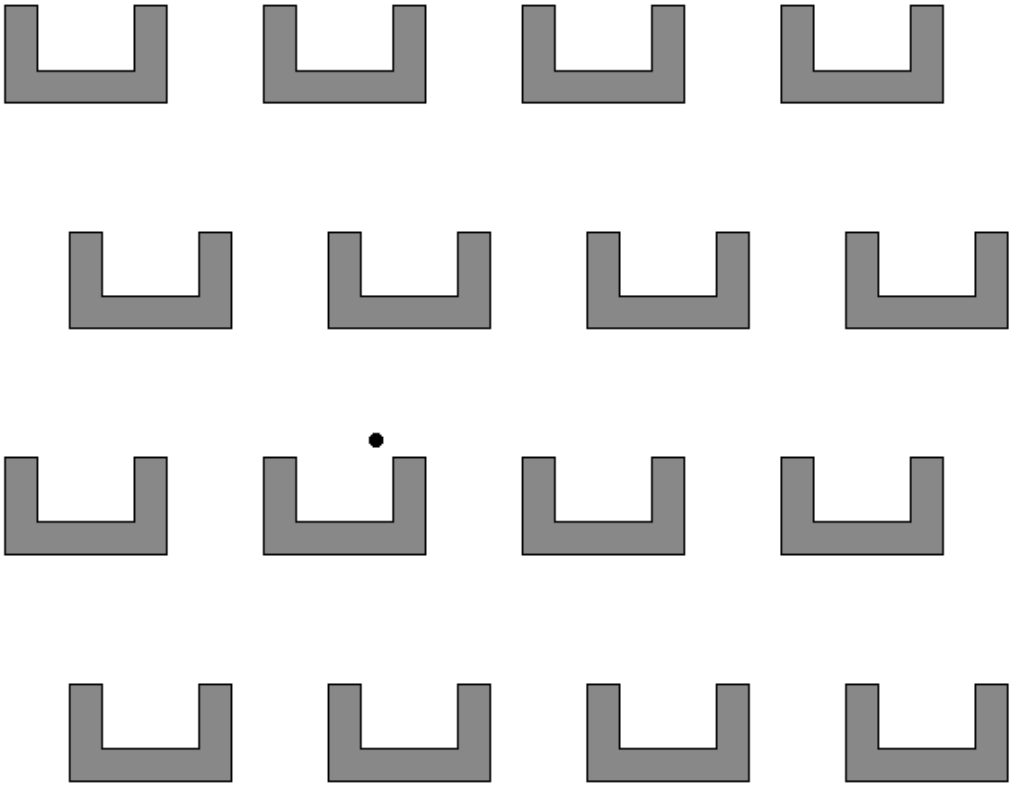