MAT 203 -- Homework #3

Classify the following wallpaper patterns:

(1)

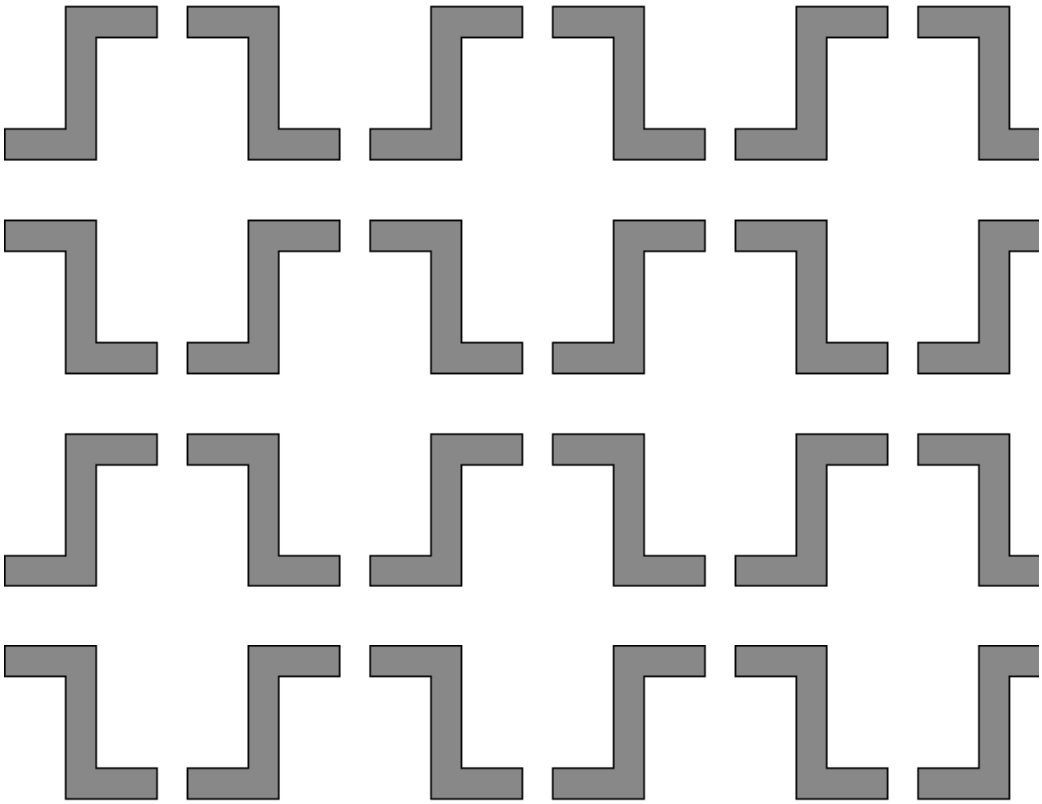

(2)

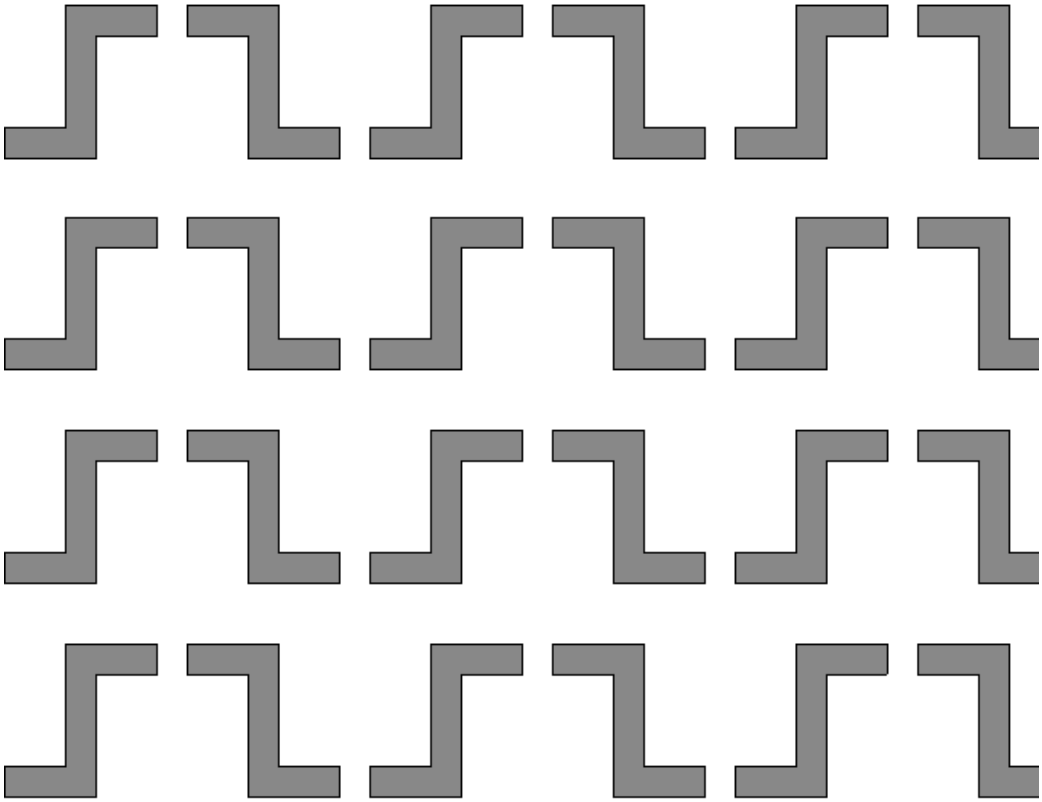

(3)

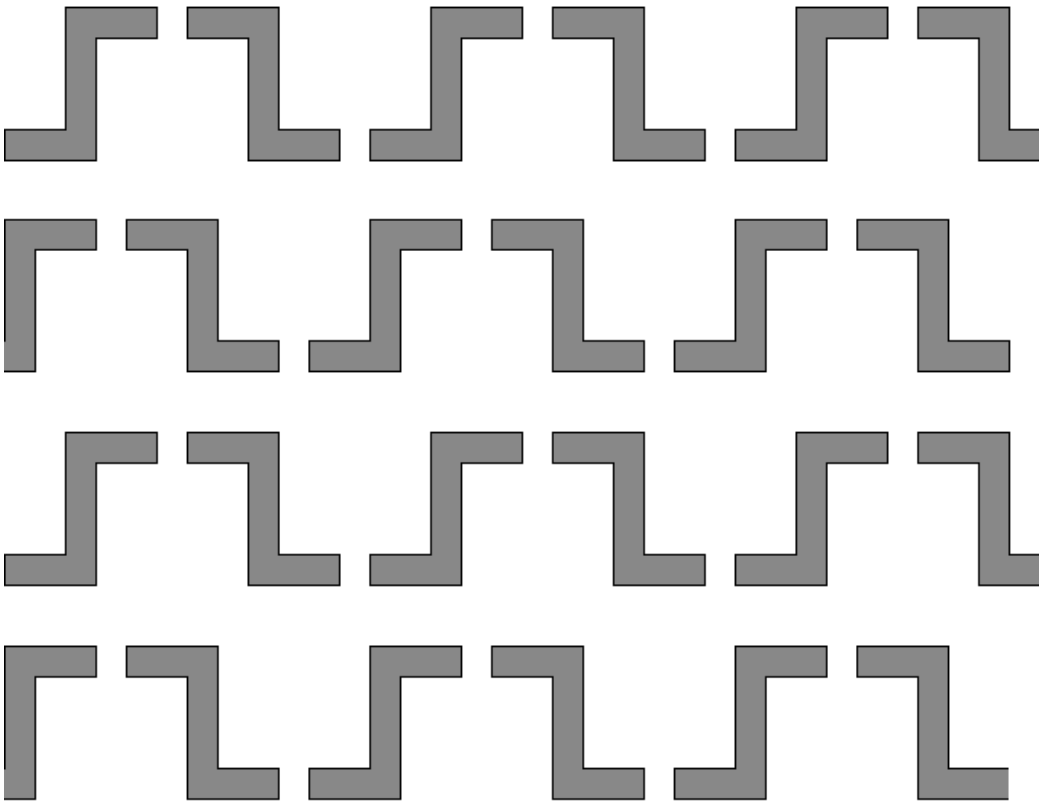

(4)

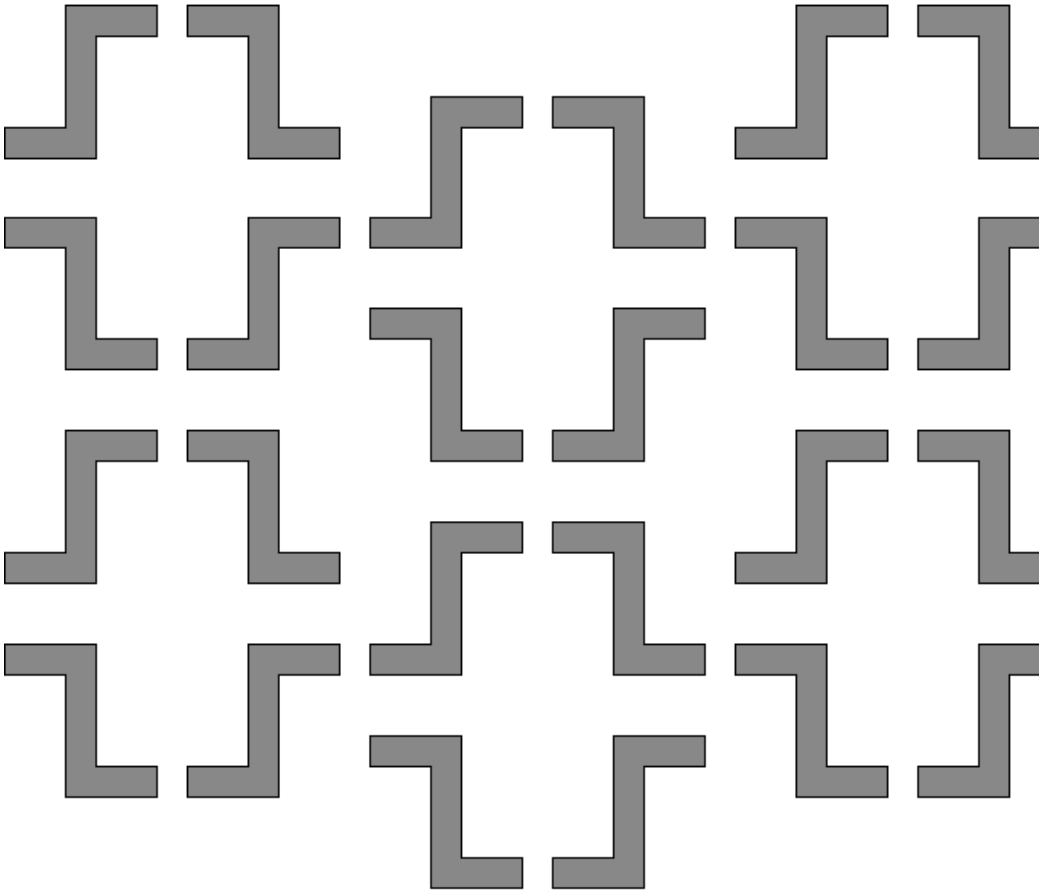

(5)

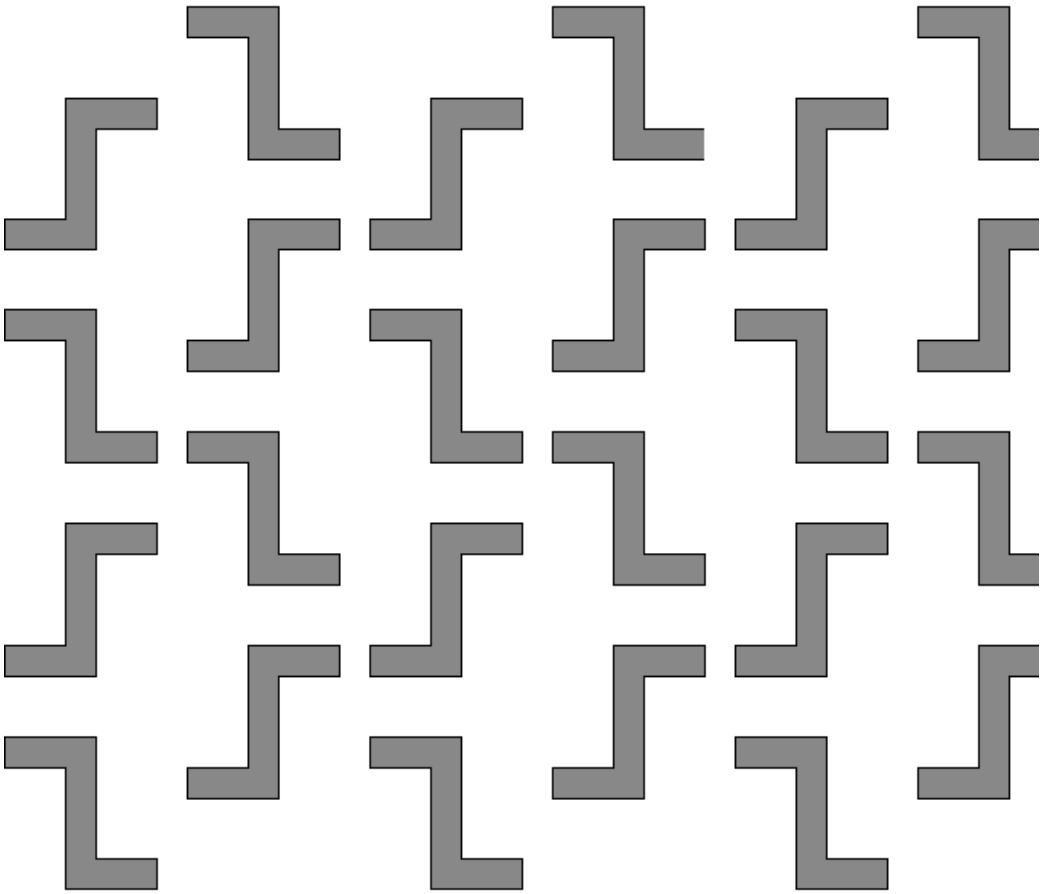